Coins Investigation

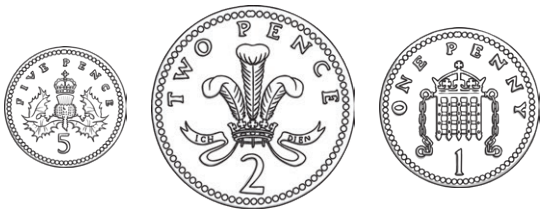

Here is a 5p, 2p and 1p coin.

What amounts of money can be made using these coins?

Write down the amounts and which coins are used.

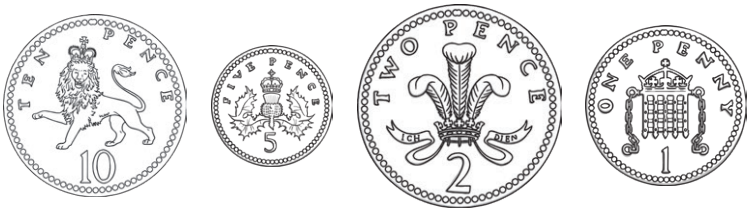

Here are 4 coins: 10p, 5p, 2p, 1p

What amounts of money can be made using these coins?

Write down the amounts and which coins are used.

visit twinkl.com

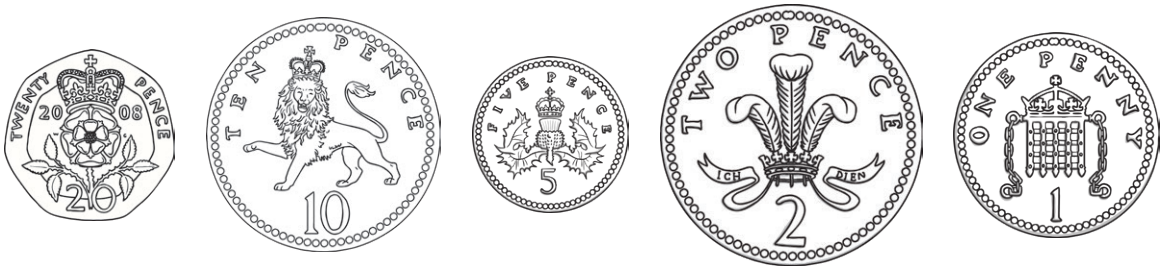

Here are 5 coins: 20p, 10p, 5p, 2p, 1p

What amounts of money can be made using these coins?

Write down the amounts and which coins are used.

visit twinkl.com

Coins Investigation **Answers**

3 coins

1p, 2p, 3p, 5p, 6p, 7p, 8p

4 coins

1p, 2p, 3p, 5p, 6p, 7p, 8p, 10p, 11p, 12p, 13p, 15p, 16p, 17p, 18p

5 coins

1p, 2p, 3p, 5p, 6p, 7p, 8p, 10p, 11p, 12p, 13p, 15p, 16p, 17p, 18p, 20p, 21p, 22p, 23p, 25p, 26p, 27p, 28p, 30p, 31p, 32p, 33p, 35p, 36p, 37p, 38p