Water Raider

Activity Sheet

Name: _____ Class: _____

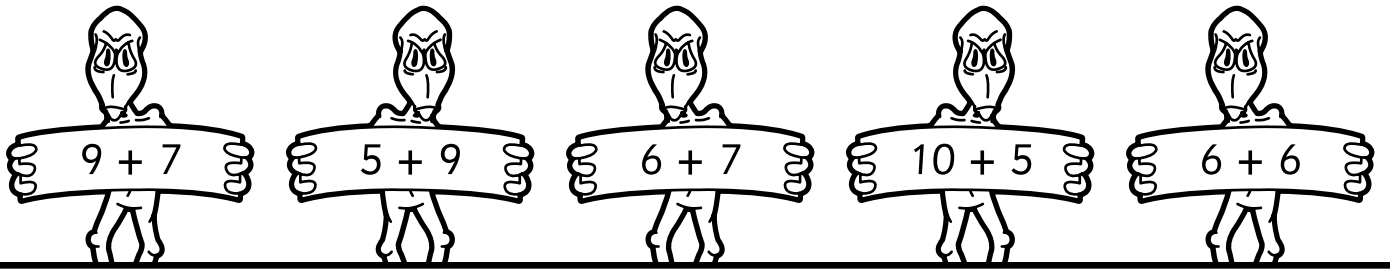

Look at the aliens below.
Put a circle around the aliens holding a calculation that equals 15.

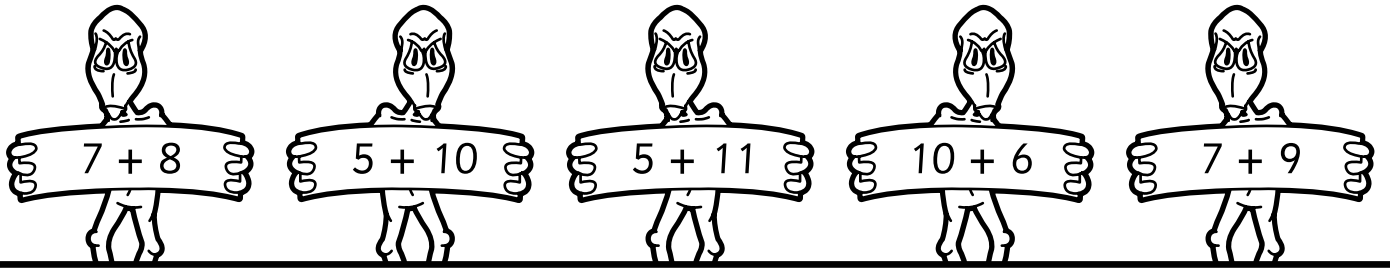

Look at the aliens below.
Put a circle around the aliens holding a calculation that equals 16.

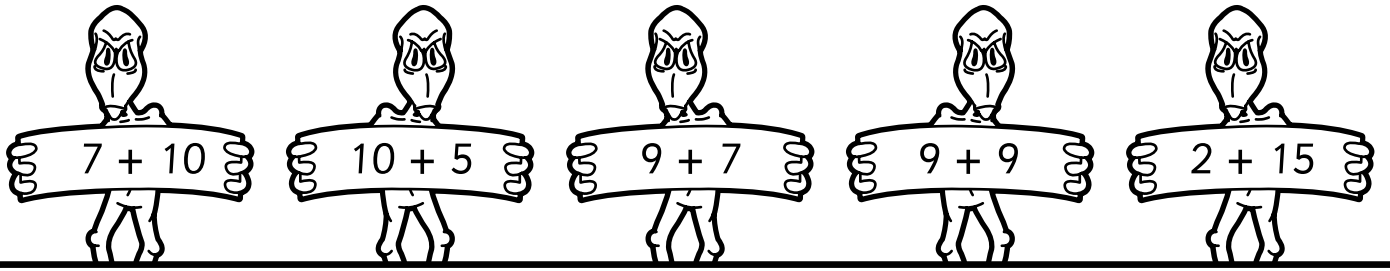

Look at the aliens below.
Put a circle around the aliens holding a calculation that equals 17.

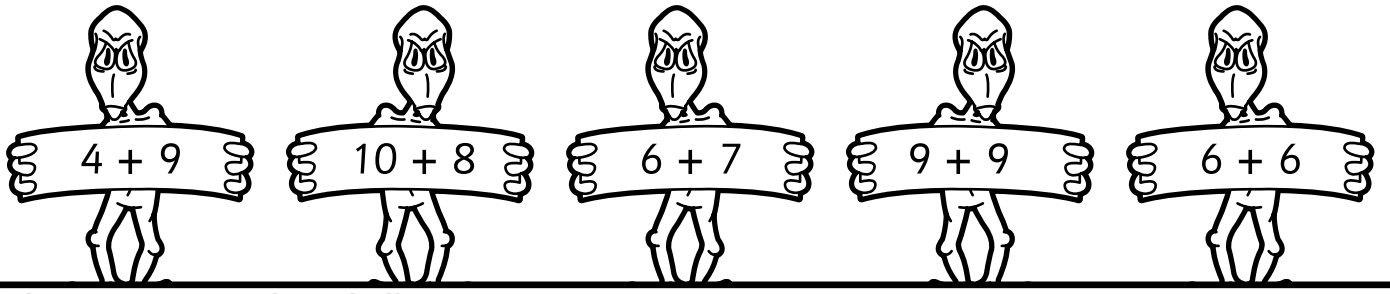

Look at the aliens below.
Put a circle around the aliens holding a calculation that equals 18.

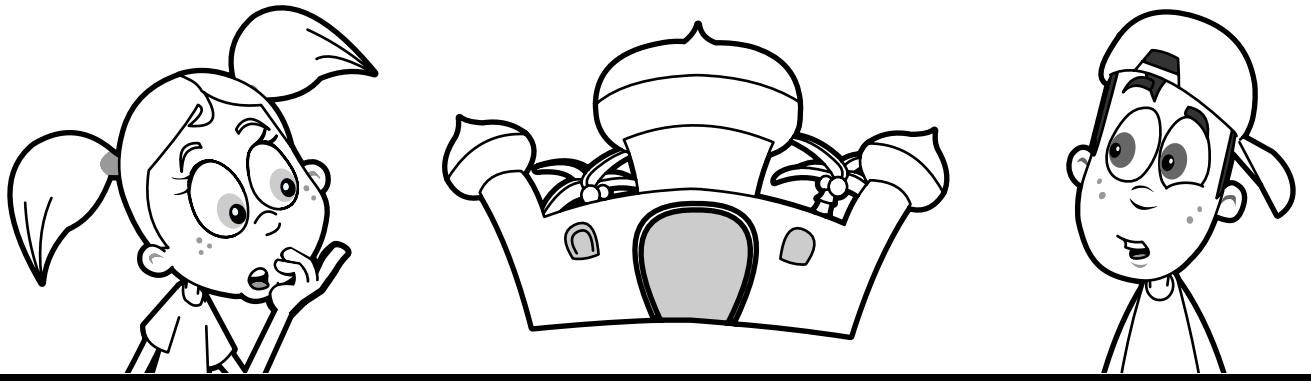

Klara's Great Number Challenge.
Using the back of this sheet, write down as many different number facts as you can that equal 15. Can you do the same for 16, 17 and 18?

© EducationCity.com
This may be reproduced for class use within current subscriber institutions.